Q1: Find the midpoint between |*DE*|(-2,6) E(5,2)

Q2: Find the midpoint between |*PQ*| P(-3,-5) Q(5,2)

Q3: Find the midpoint between |*YZ*| Y(-2,2) Z(5,-5)

Q4: Find the midpoint between |*MN*| M(-2,3) N(4,-4)